# Maths – Grade 4
## Topic: Digital time

**Name:** _____

**Write the digital time below each clock.**

1.

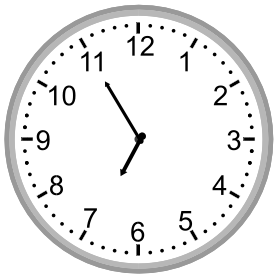

2.

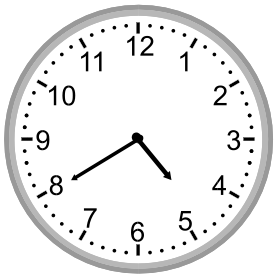

3.

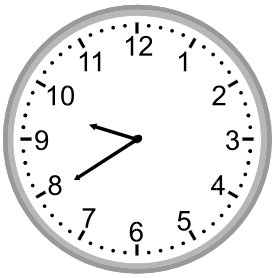

4.

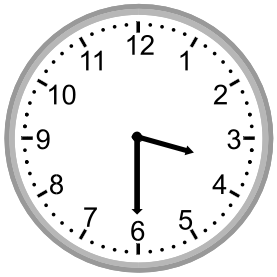

5.

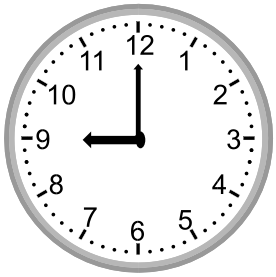

6.

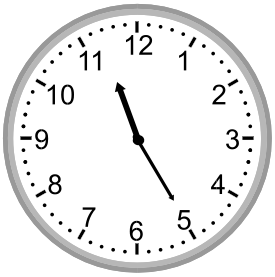

7.

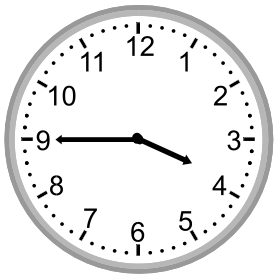

8.

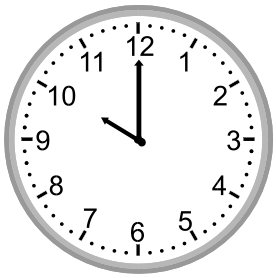

9.

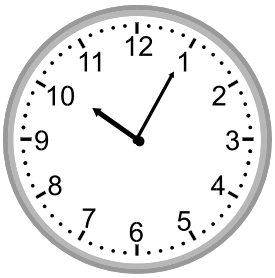